Ant Anatomy

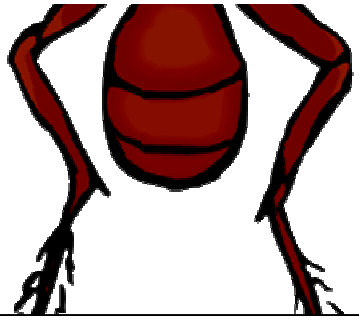

Cut out rectangles. Stack together (smallest to largest) with cover on top and staple.

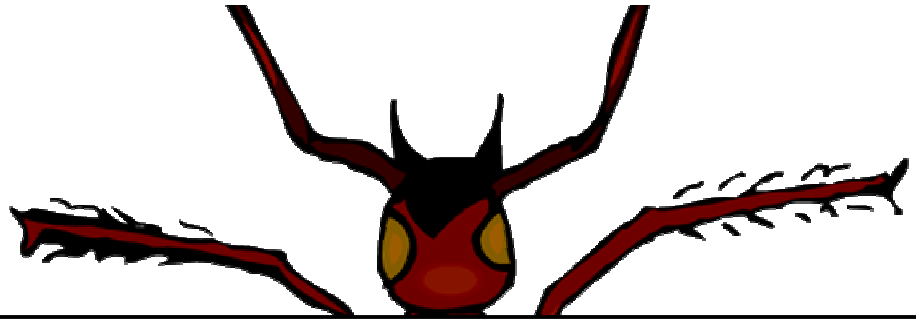

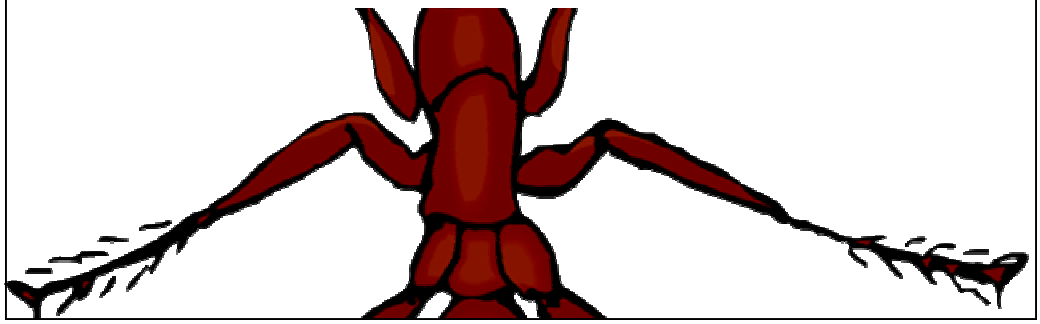

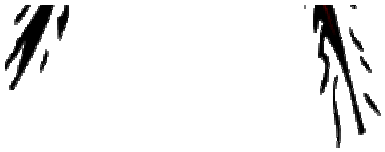

What kind of eyes do ants have?

_____

How many stomachs do ants have?

_____

What are their stomach's used for?

_____

What is the name of their hard outer shell? _____

How many legs do ants have? _____

How many antenna do ants have? _____

www.homeschoolshare.com